Representing Numbers to 50

1.

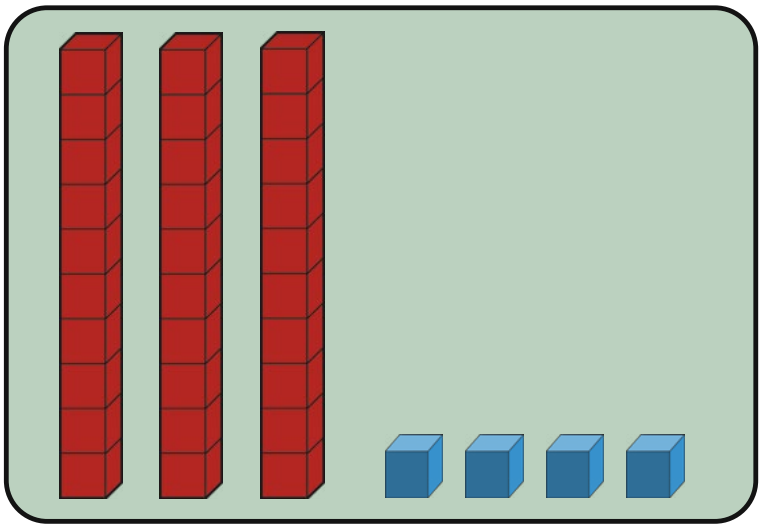

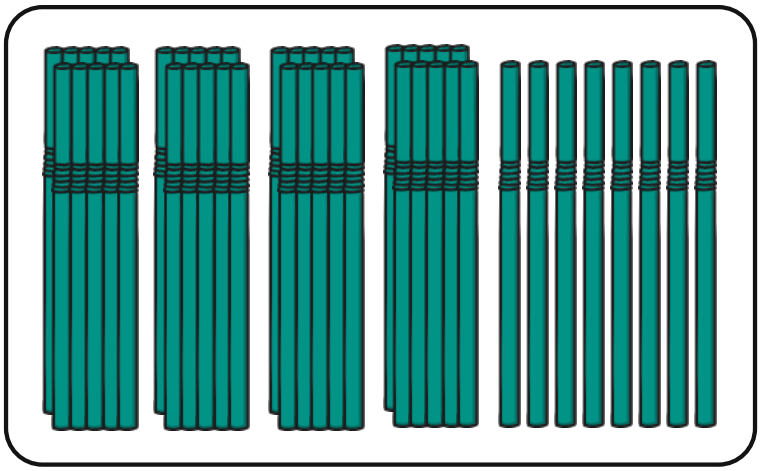

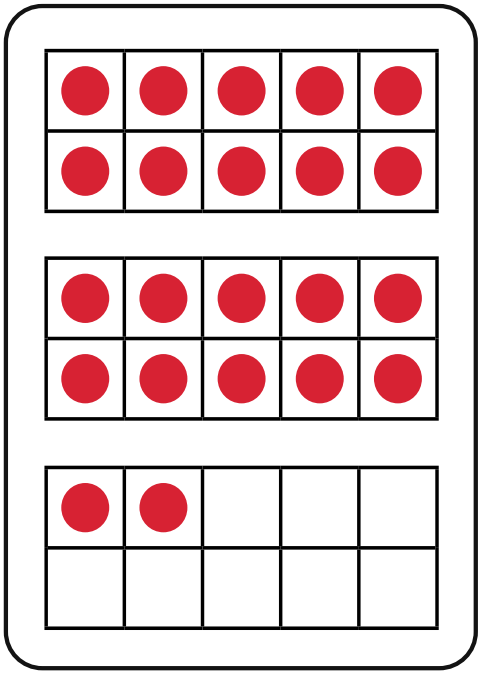

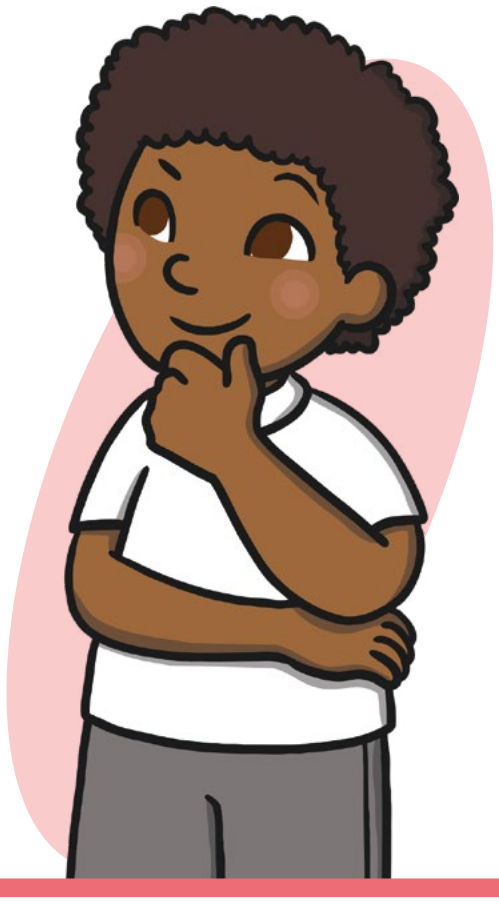

Write the correct number in each box.

2. Mo has been writing numbers in different ways. Tick if he is correct.

3 tens and 4 ones

43

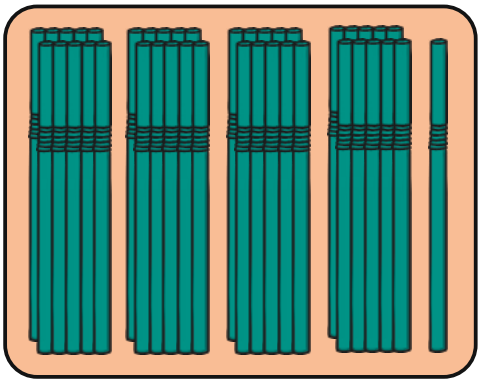

forty-one

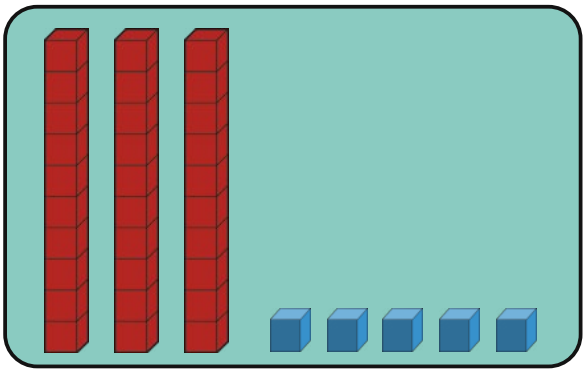

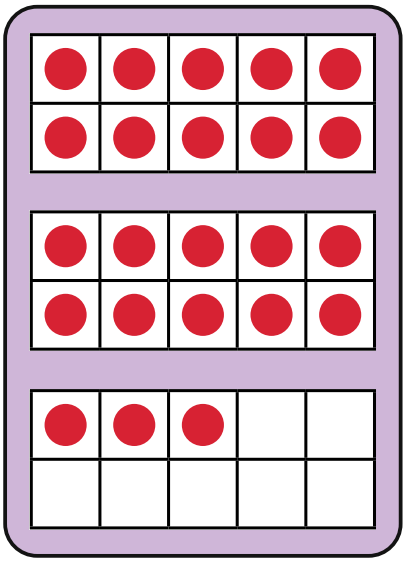

3 tens
and 5 ones

24

For the pairs you didn't tick, explain why they don't match.

For each clue, use the digits **4**, **6** and **3** to make a 2-digit number less than 50.

Clue	Number
A number which has 3 ones:	☐ ☐
A number which would fit between 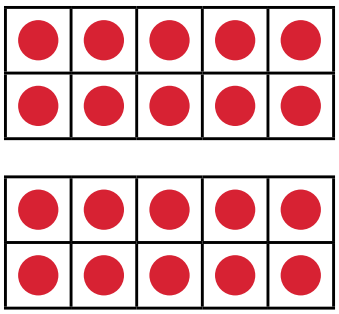 and 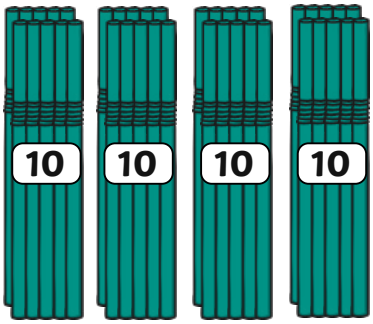 :	☐ ☐
A number greater than 40:	☐ ☐
The largest number:	☐ ☐
A number with this many tens: 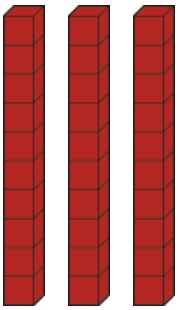	☐ ☐